QUESTION 8 (10 marks)

(a) Show that $\frac{1}{x-2} - \frac{1}{x+3} = \frac{5}{(x-2)(x+3)}$.

(1 mark)

Let $f(x) = \frac{5}{(x-2)(x+3)}$.

(b)

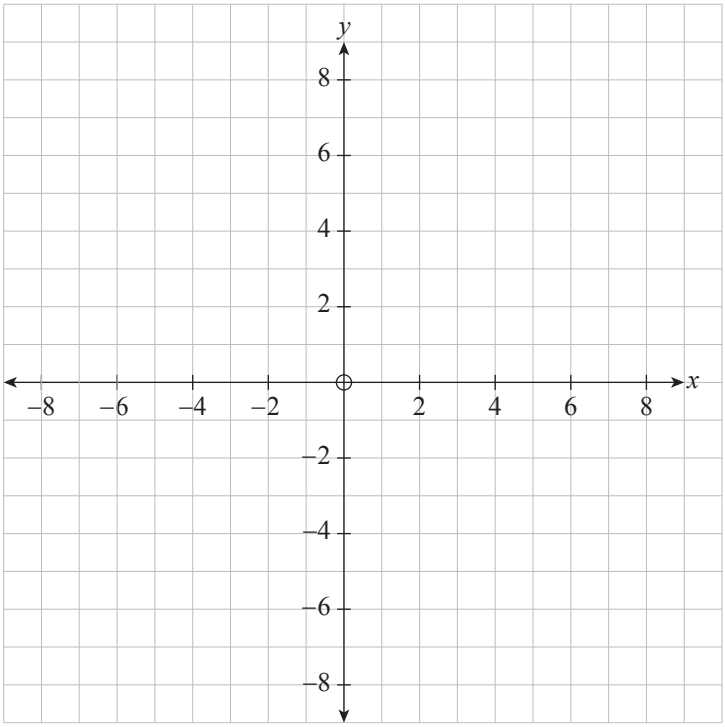

Figure 5

(3 marks)

(i) Draw the graph of $y = f(x)$ on the axes in Figure 5.

(ii)

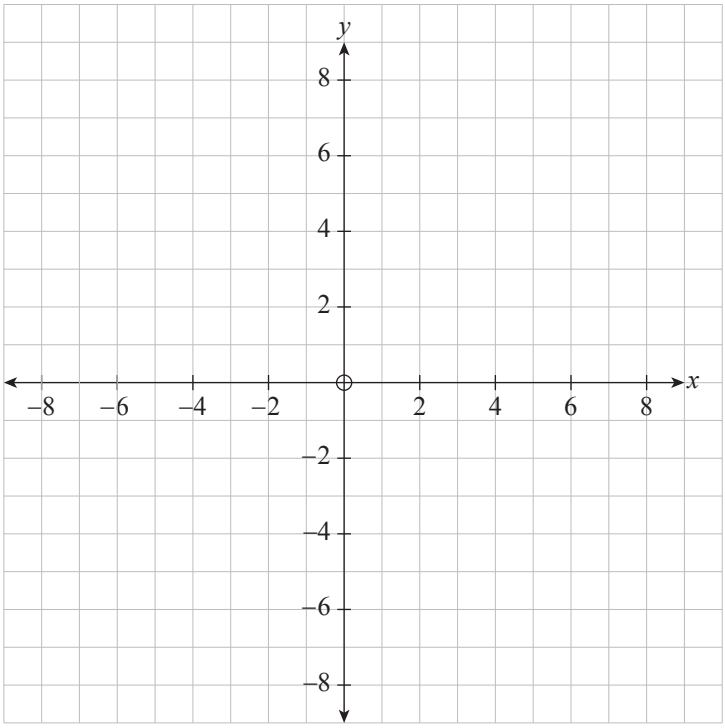

Figure 6 (1 mark)

Draw the graph of $y = \left| f(x) \right|$ on the axes in Figure 6.

(iii)

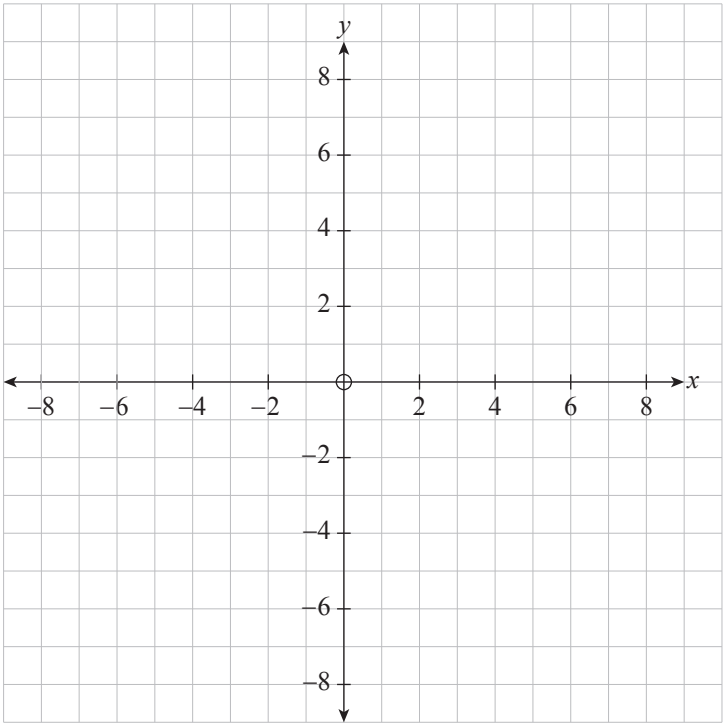

Figure 7 (2 marks)

Draw the graph of $y = \left| f(x) \right| - f(x)$ on the axes in Figure 7.

(c) Find the exact area between the graph of $y = \left| f\left(x\right) \right| - f\left(x\right)$, the x-axis, and the lines $x = -2$ and $x = 1$.

(3 marks)